Name Date

HOME LINK 4•1

Reading Thermometers *continued*

Write the temperature shown by each thermometer.
Write °F with the temperature.

5. 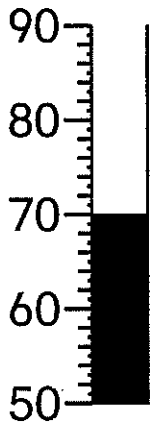

_____

6. 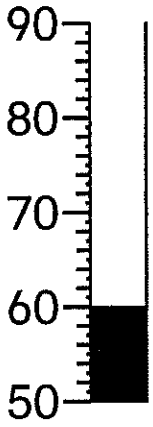

_____

7. 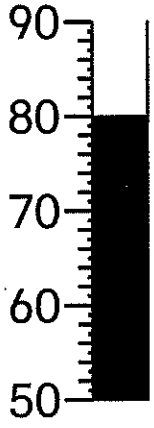

_____

8. 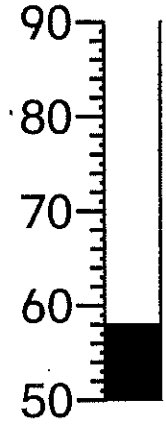

_____

Color the thermometer to show each temperature.

9. 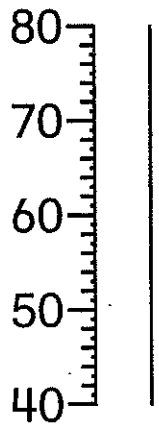

70°F

10. 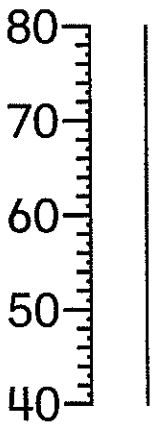

50°F

11. 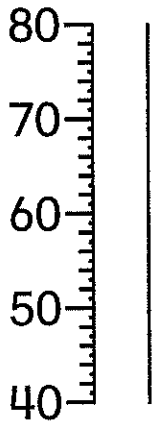

60°F

12. 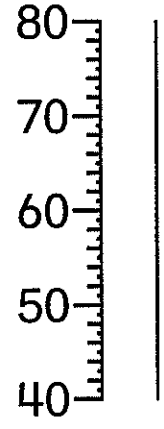

72°F

Practice

13. Make a tally for 16.

_____

14. Make a tally for 25.

_____